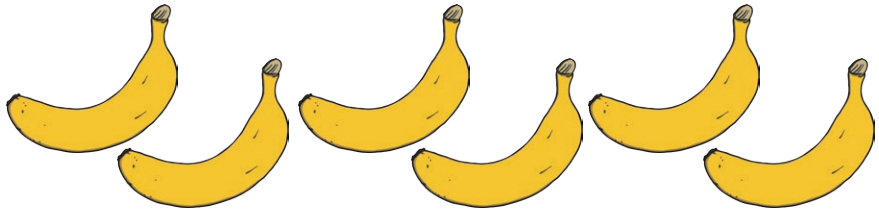

1 + ☐ = 6

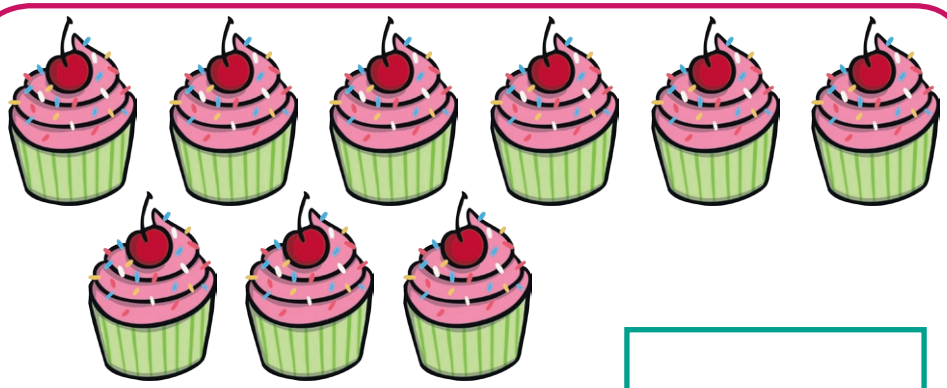

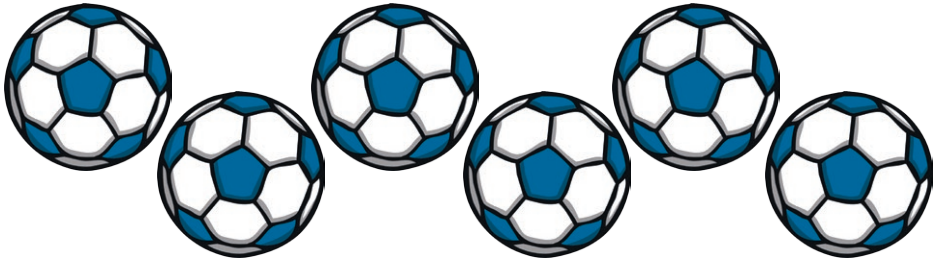

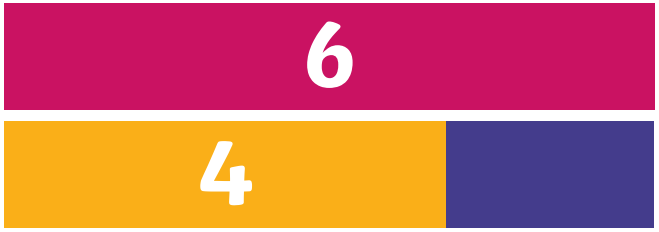

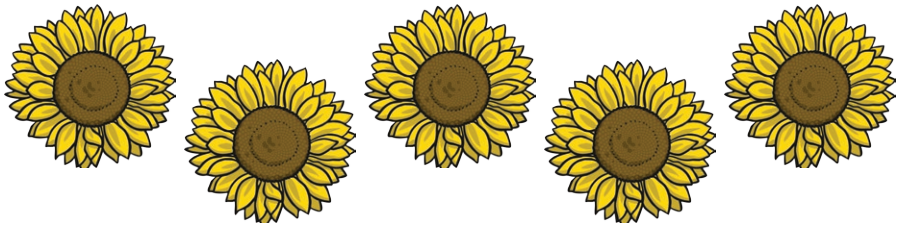

I had some cupcakes. I bought 6 more and now I have 9. How many cupcakes did I start with?

☐

5 - ☐ = 4

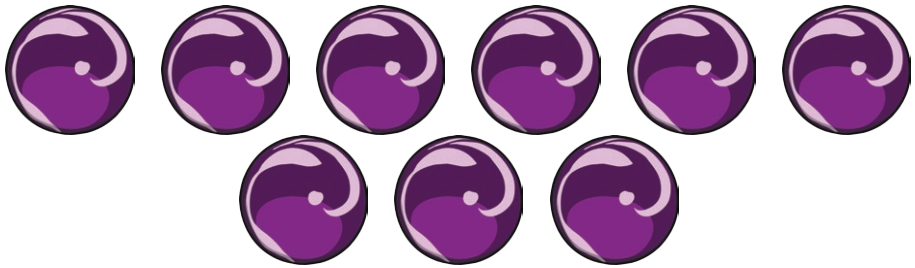

9 - ☐ = 7

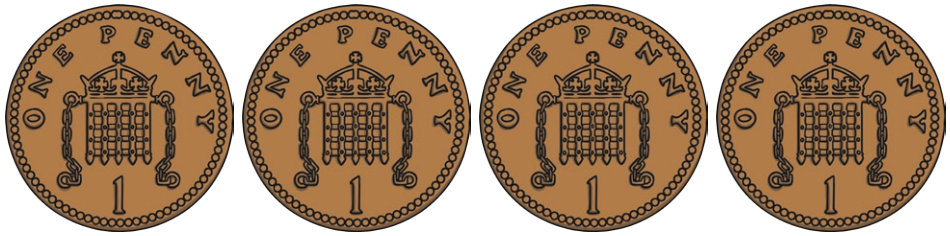

I had some pennies. I found 4 more and now I have 6. How many pennies did I start with?

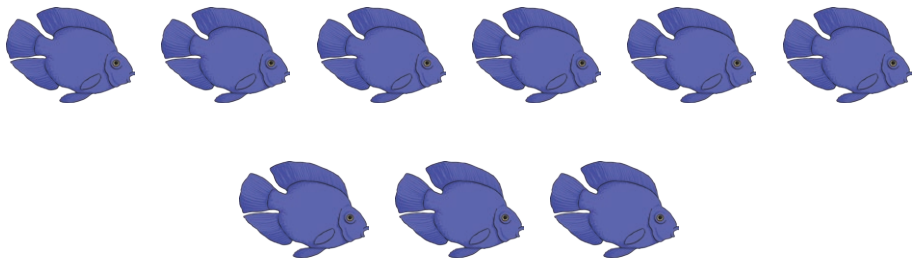

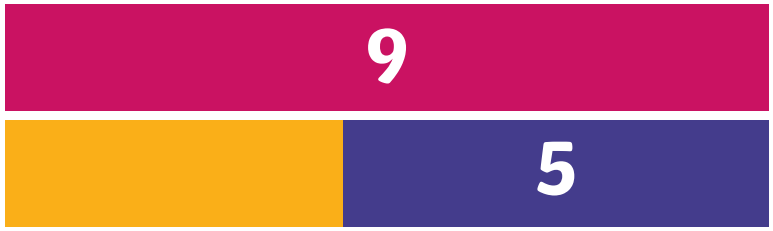

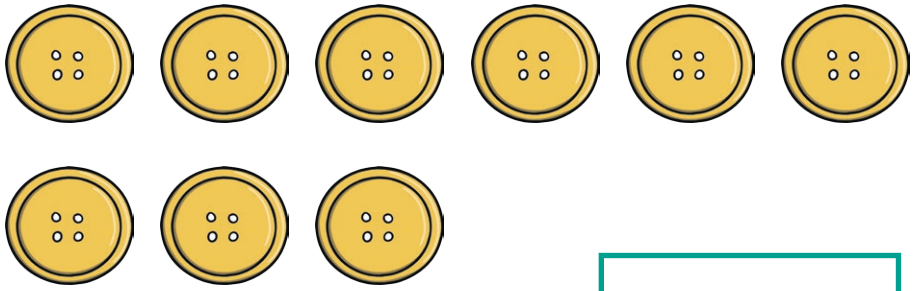

9 = 3 + ☐

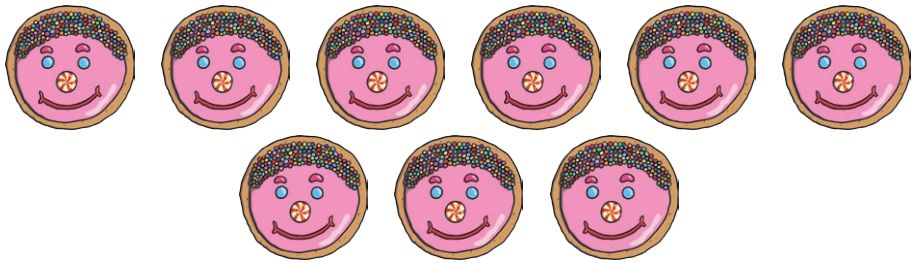

3 + ☐ = 9

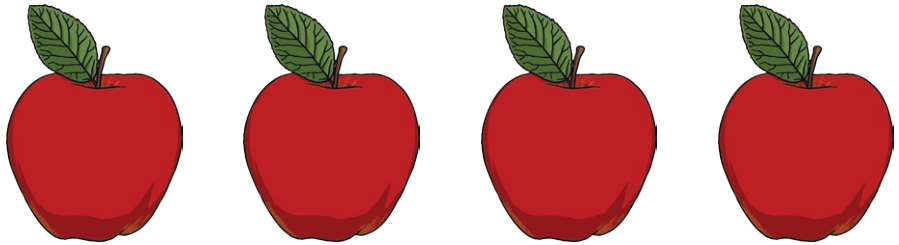

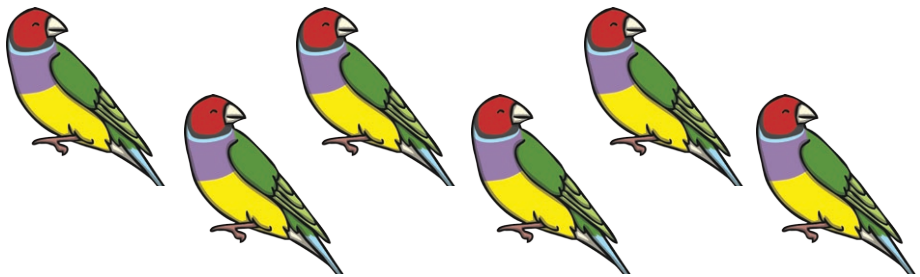

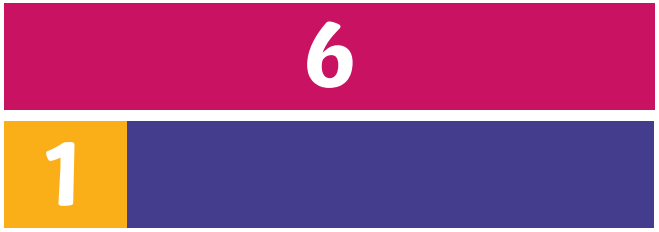

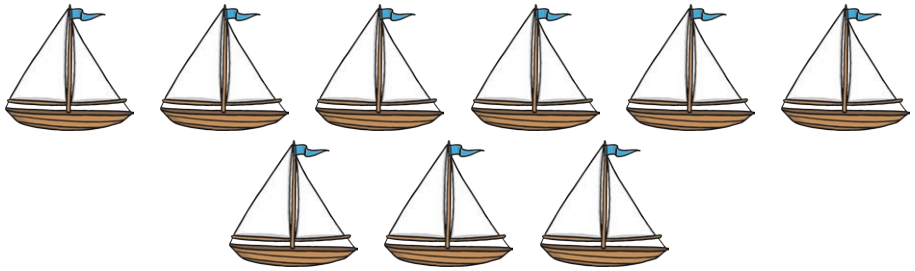

I had some apples. I bought 5 more and now I have 9. How many apples did I start with?

9 - ☐ = 2

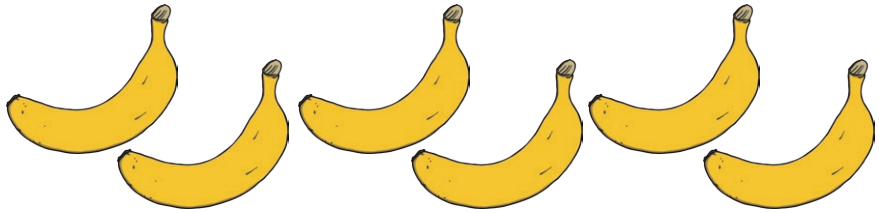

1 + 5 = 6

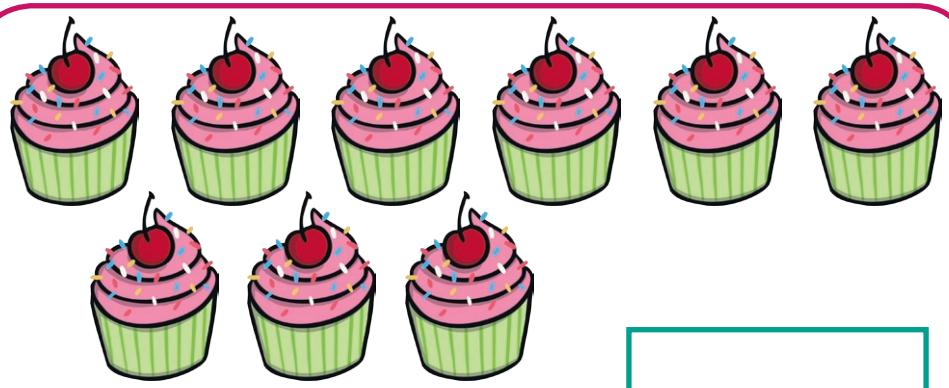

I had some cupcakes. I bought 6 more and now I have 9. How many cupcakes did I start with?

3

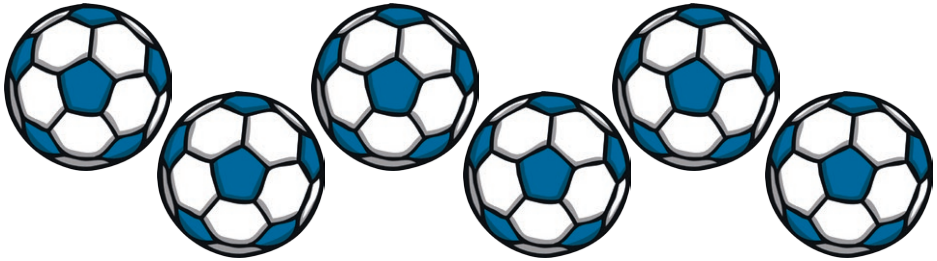

6	
4	2

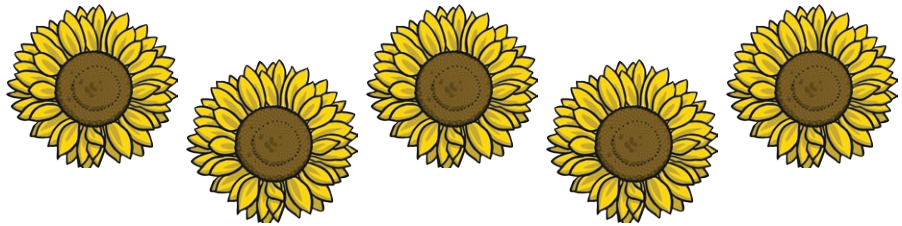

5 - 1 = 4

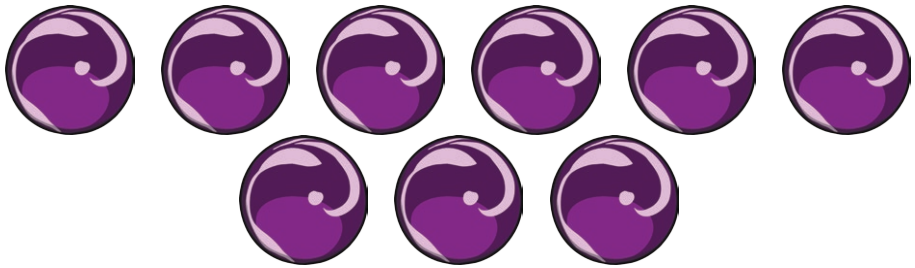

9 - 2 = 7

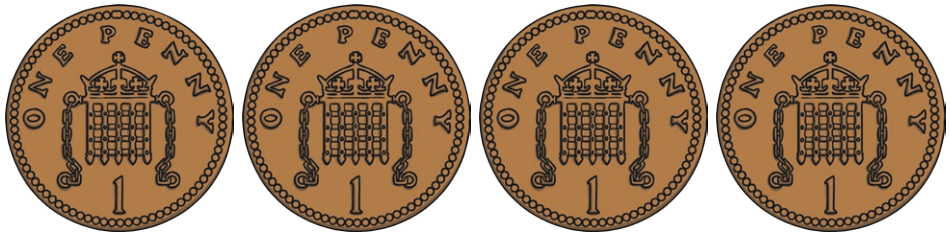

I had some pennies. I found 4 more and now I have 6. How many pennies did I start with?

2

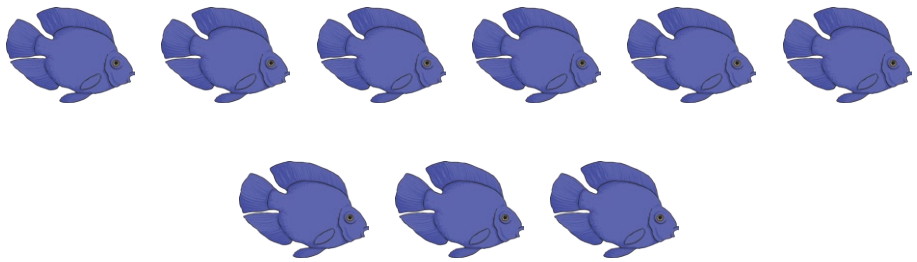

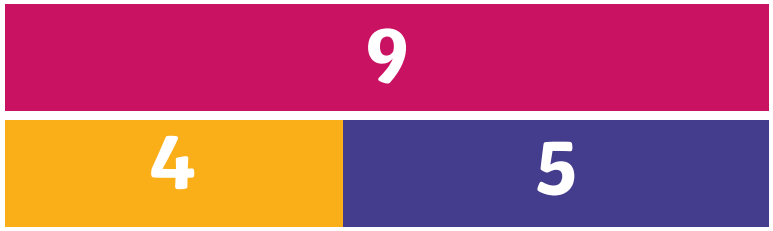

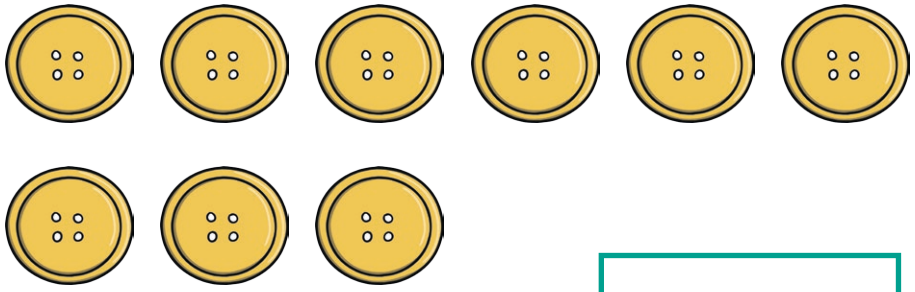

9 = 3 + 6

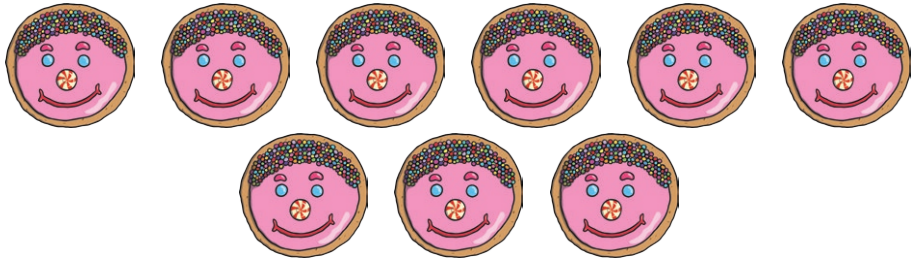

$3 + \boxed{6} = 9$

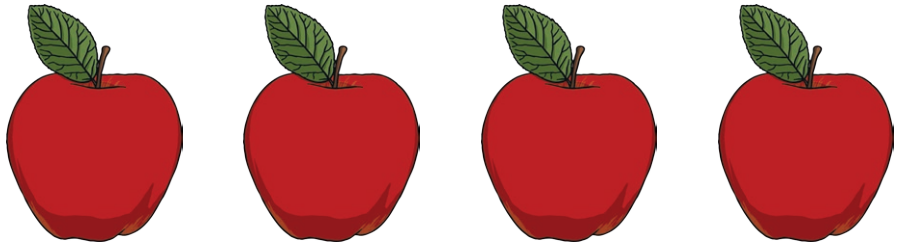

I had some apples. I bought 5 more and now I have 9. How many apples did I start with?

$\boxed{4}$

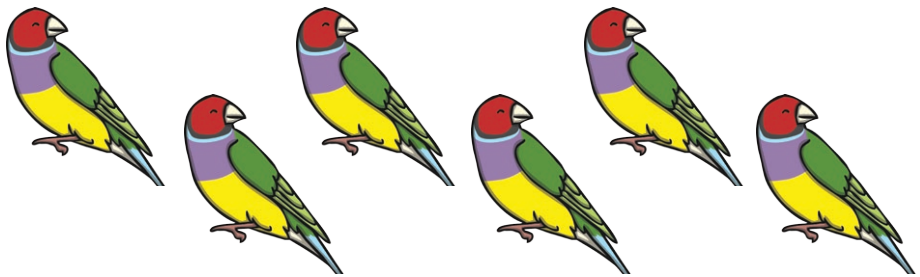

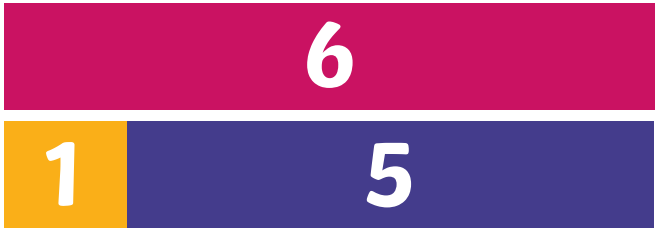

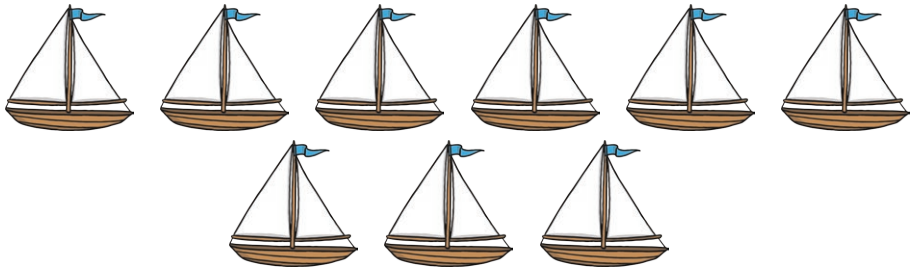

$9 - \boxed{7} = 2$